nombre .....

curso ..... fecha .....

FRACCIONES

Colorea la cantidad indicada y a continuación responde:

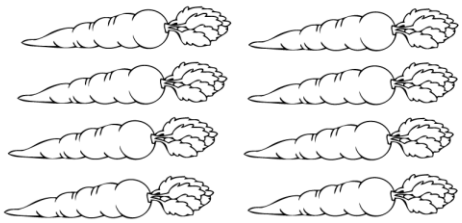 ¼	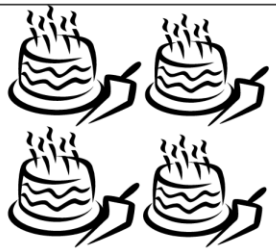 ½
¼ de 8 =	½ de 4 =
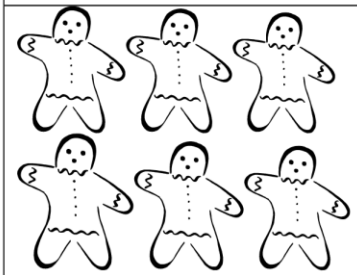 1/3	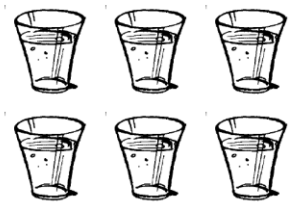 ½
1/3 de 6 =	½ de 6 =

Colorea:

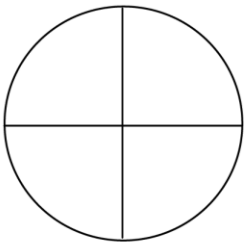 ½	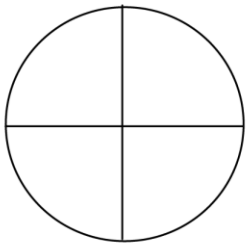 ¼
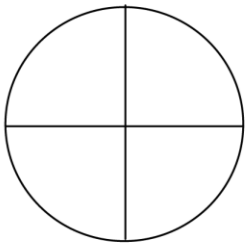 ¾	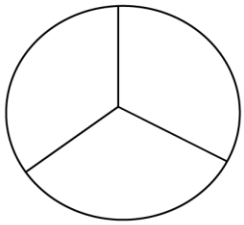 1/3

actiludis.com

CURRÍCULUMENLÍNEA
Recursos para el aprendizaje MINEDUC